Name: Date:
Grade:

Find the Diameter of each circle by measuring. Use centimeters.

1)

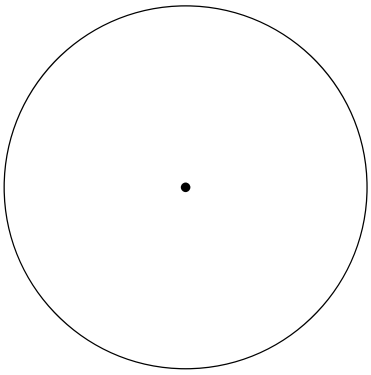

2)

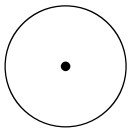

3)

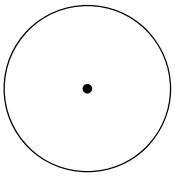

4)

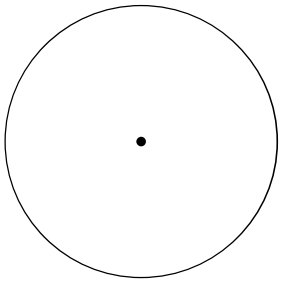

5)

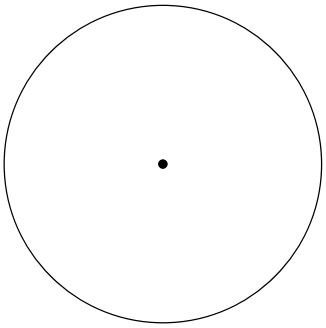

6)

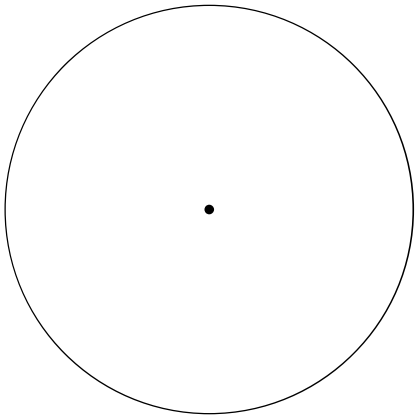

© Worksheet Kids 2025