Date: _____ Name: _____ Grade: _____

Worksheet Kids
Sharing knowledge

Write the time shown on each clock

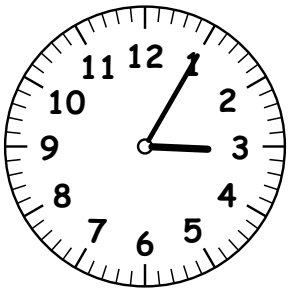

_____

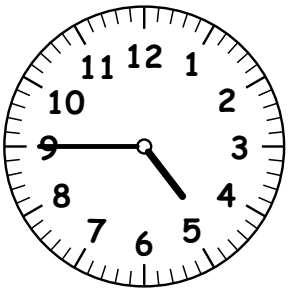

_____

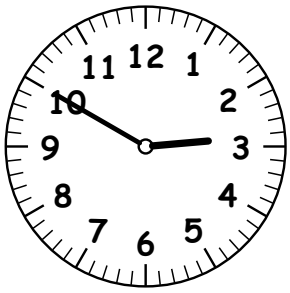

_____

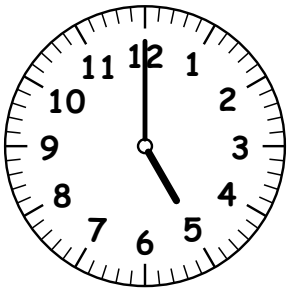

_____

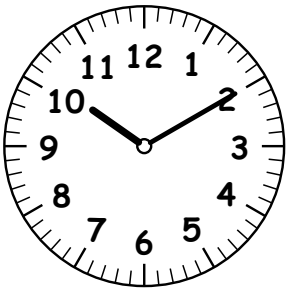

_____

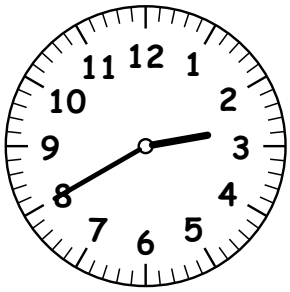

_____

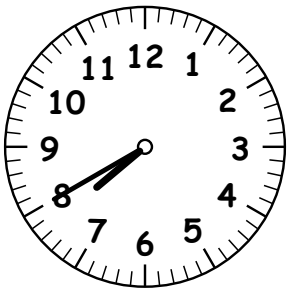

_____

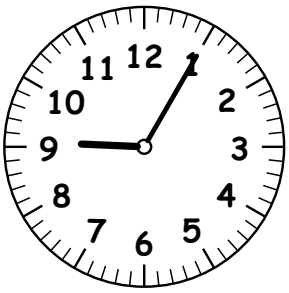

_____

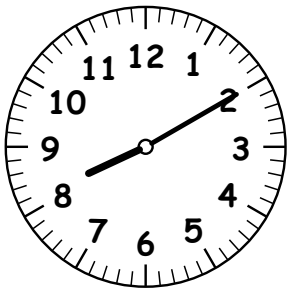

_____

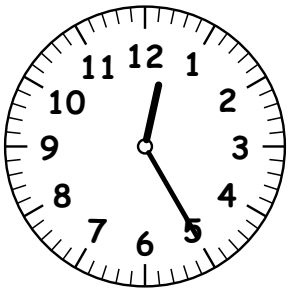

_____

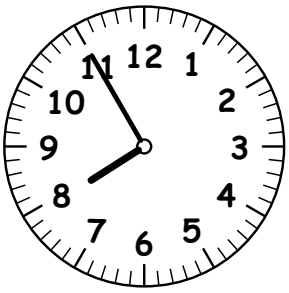

_____

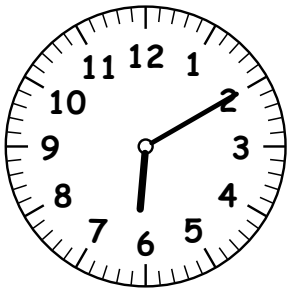

_____

© Worksheet Kids 2019